Cambridge International Examinations
Cambridge International General Certificate of Secondary Education

DESIGN AND TECHNOLOGY **0445/12**

Paper 1 Product Design **October/November 2015**

1 hour 15 minutes

Candidates answer on the pre-printed A3 Answer Sheets.

Additional Materials: Standard drawing equipment and coloured pencils.

READ THESE INSTRUCTIONS FIRST

Write your Centre number, candidate number and name in the spaces on **both** printed Answer Sheets.
Write in dark blue or black pen.
You may use an HB pencil for any diagrams, graphs or rough working.
Do not use staples, paper clips, glue or correction fluid.
DO **NOT** WRITE IN ANY BARCODES.

Answer **one** question.
Write/draw your answers in the spaces provided on the Answer Sheets.
You may use a calculator.

At the end of the examination, fasten all your work securely together.
The number of marks is given in brackets [ ] at the end of each question or part question.
The total of the marks for this paper is 50.

This document consists of **4** printed A4 pages and **2** A3 Inserts.

DC (AC/JG) 101530/3
© UCLES 2015

CAMBRIDGE International Examinations

https://xtremepape.rs/

Answer **one** question only on the pre-printed A3 Answer Sheets provided.

1

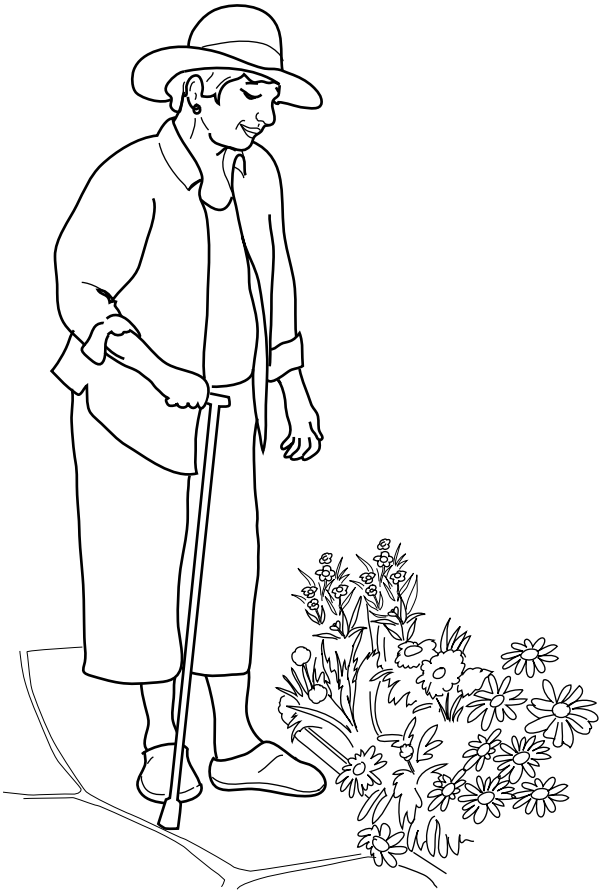

Some people find it difficult to kneel when gardening.

Design a kneeling aid which will allow people to tend their plants.

(a) List **four** additional points about the function of such a kneeling aid that you consider to be important. [4]

(b) Use sketches and notes to show **two** additional features that the kneeling aid could include. [4]

(c) Develop and sketch **three** ideas for the kneeling aid. [12]

(d) Evaluate your ideas and justify why you have chosen **one** idea to develop more fully. [8]

(e) Draw, using a method of your own choice, a full solution to the problem. Include construction details and major dimensions. [12]

(f) Suggest **two** suitable specific materials for your solution and give reasons for your choice. [4]

(g) Outline a method used to manufacture **one** part of your solution. [6]

© UCLES 2015

https://xtremepape.rs/

2

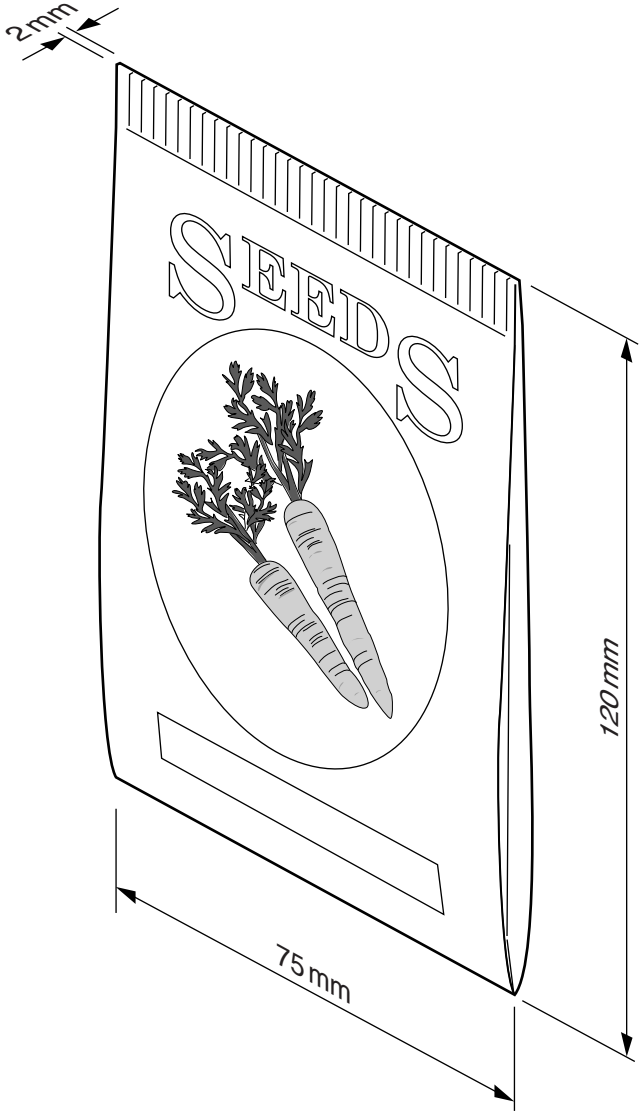

A garden centre wishes to promote six different types of vegetable seed.

Design a point of sale stand which will display and allow access to ten packets of each type of seed.

(a) List **four** additional points about the function of such a display stand that you consider important. [4]

(b) Use sketches and notes to show **two** different methods that could be used to make a point of sale display stand waterproof. [4]

(c) Develop and sketch **three** ideas for the display stand. [12]

(d) Evaluate your ideas and justify why you have chosen **one** idea to develop more fully. [8]

(e) Draw, using a method of your own choice, a full solution to the problem. Include construction details and major dimensions. [12]

(f) Suggest **two** suitable specific materials for your solution and give reasons for your choice. [4]

(g) Outline a method used to manufacture **one** part of your solution. [6]

https://xtremepape.rs/

3

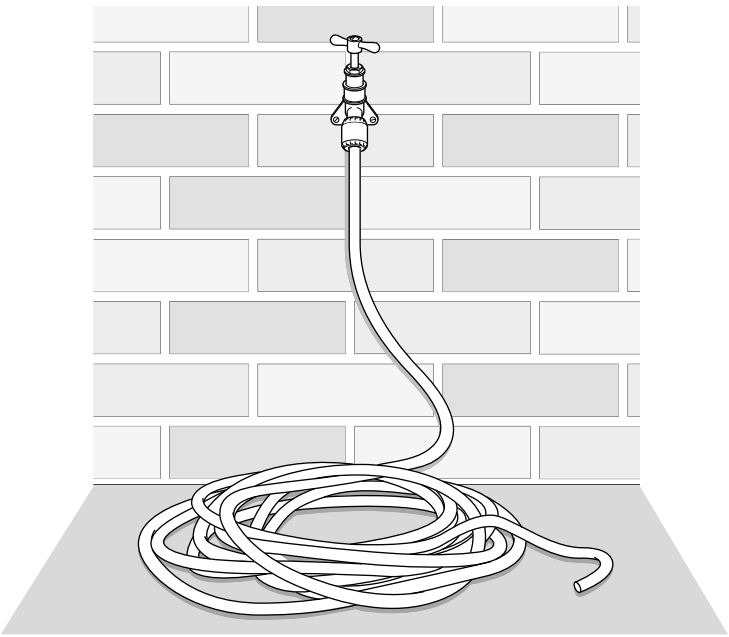

Hosepipes can be untidy.

Design a hose pipe storage system that will allow a hose pipe to be used and stored whilst connected to a tap.

(a) List **four** additional points about the function of such a hosepipe storage system that you consider important. [4]

(b) Use sketches and notes to show **two** methods that would allow two pieces of hosepipe to be joined and separated quickly and easily. [4]

(c) Develop and sketch **three** ideas for the hosepipe storage system. [12]

(d) Evaluate your ideas and justify why you have chosen **one** idea to develop more fully. [8]

(e) Draw, using a method of your own choice, a full solution to the problem. Include construction details and major dimensions. [12]

(f) Suggest **two** suitable specific materials for your solution and give reasons for your choice. [4]

(g) Outline a method used to manufacture **one** part of your solution. [6]

Permission to reproduce items where third-party owned material protected by copyright is included has been sought and cleared where possible. Every reasonable effort has been made by the publisher (UCLES) to trace copyright holders, but if any items requiring clearance have unwittingly been included, the publisher will be pleased to make amends at the earliest possible opportunity.

To avoid the issue of disclosure of answer-related information to candidates, all copyright acknowledgements are reproduced online in the Cambridge International Examinations Copyright Acknowledgements Booklet. This is produced for each series of examinations and is freely available to download at www.cie.org.uk after the live examination series.

Cambridge International Examinations is part of the Cambridge Assessment Group. Cambridge Assessment is the brand name of University of Cambridge Local Examinations Syndicate (UCLES), which is itself a department of the University of Cambridge.

© UCLES 2015

https://xtremepape.rs/